


Measure Mass 1

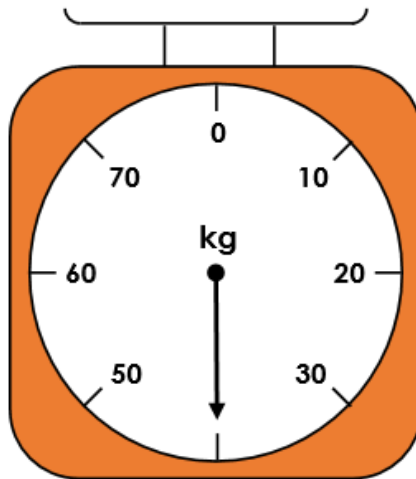
1a. What mass is the arrow showing on this scale?



VF


Measure Mass 1

1b. What mass is the arrow showing on this scale?



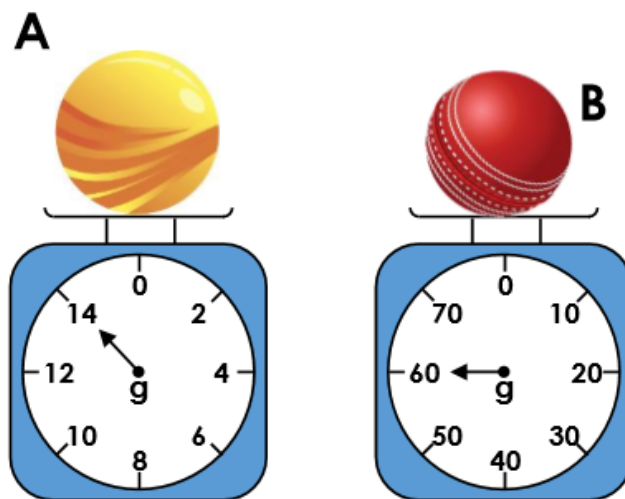
VF

2a. Which object is the heaviest?




VF

2b. Which object is the lightest?




VF

3a. How much does each object weigh?



VF

3b. How much does each object weigh?



VF